


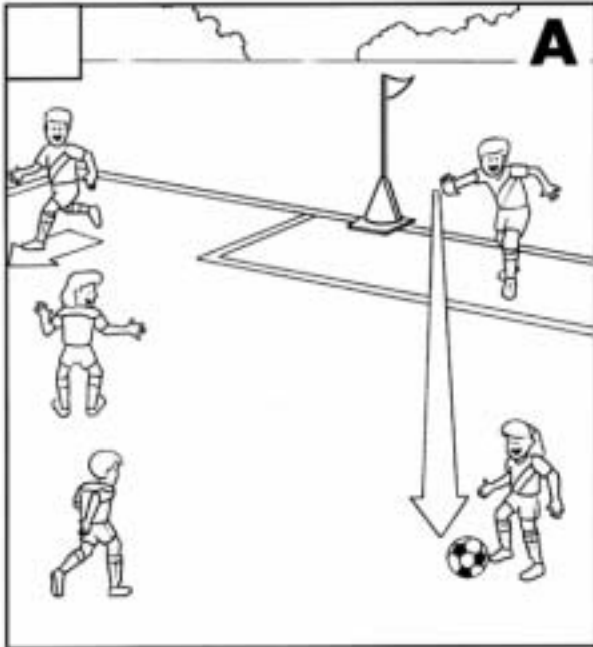


Create a Goal

Here are 4 pictures showing a team building a goal. They are out of order. Can you number them 1, 2, 3, 4 in the correct order?



How many passes were needed to score the goal? _____

Remember a throw from a goalkeeper is a throwing “pass.”